Datum: …./…./….

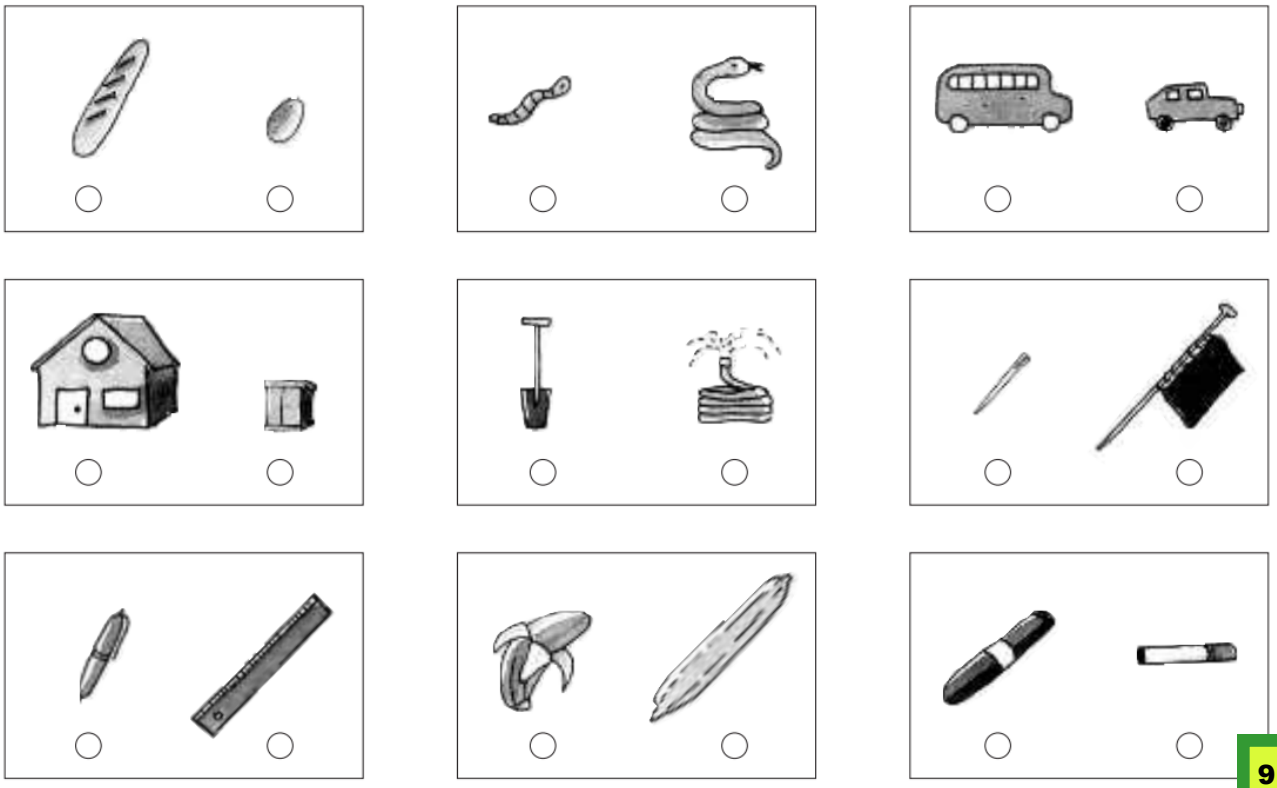

wat is langer? wat is korter? vergelijk en kleur het cirkeltje

9

Datum: …./…./….

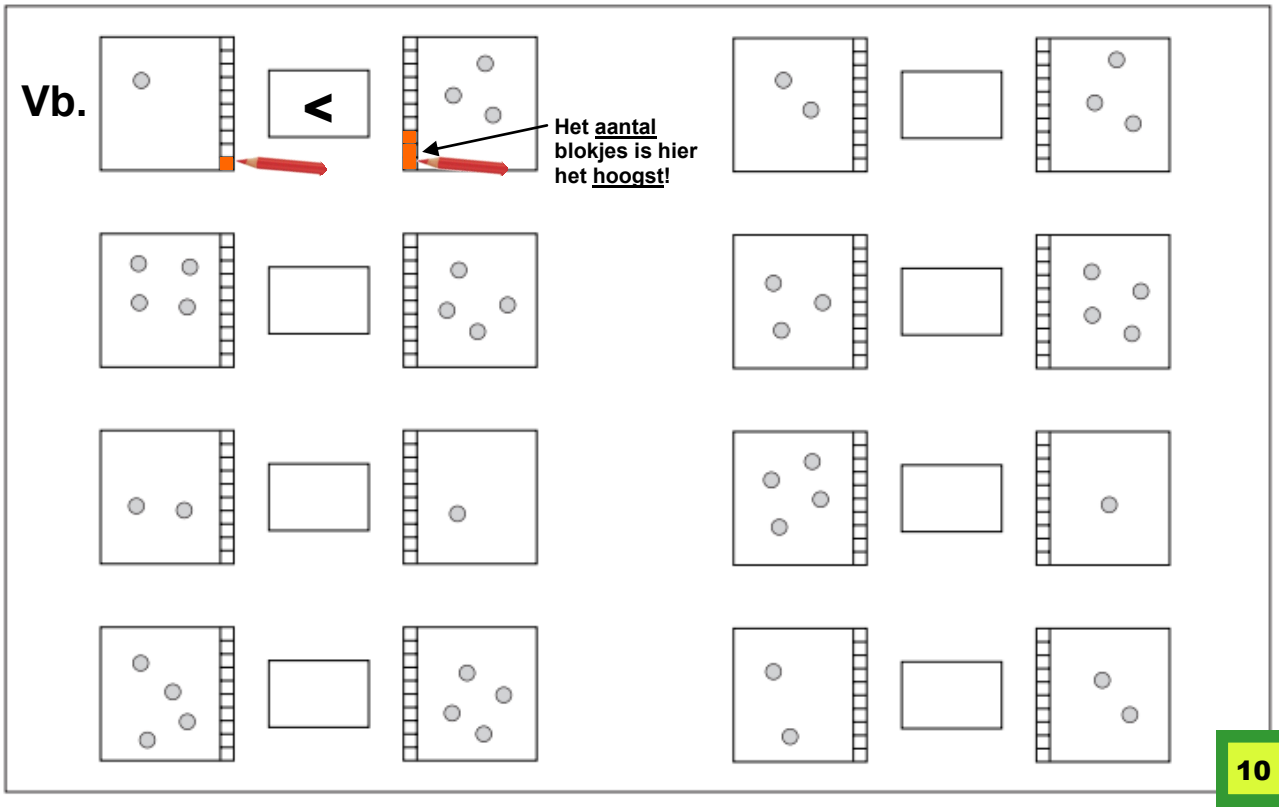

vergelijk en vul in: > = <

10